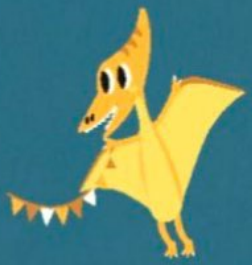

KAVAKLI ANAOKULU EV ETKINLIKLERI 2022

DiKKat-Algı Geliştirme Çalışmaları

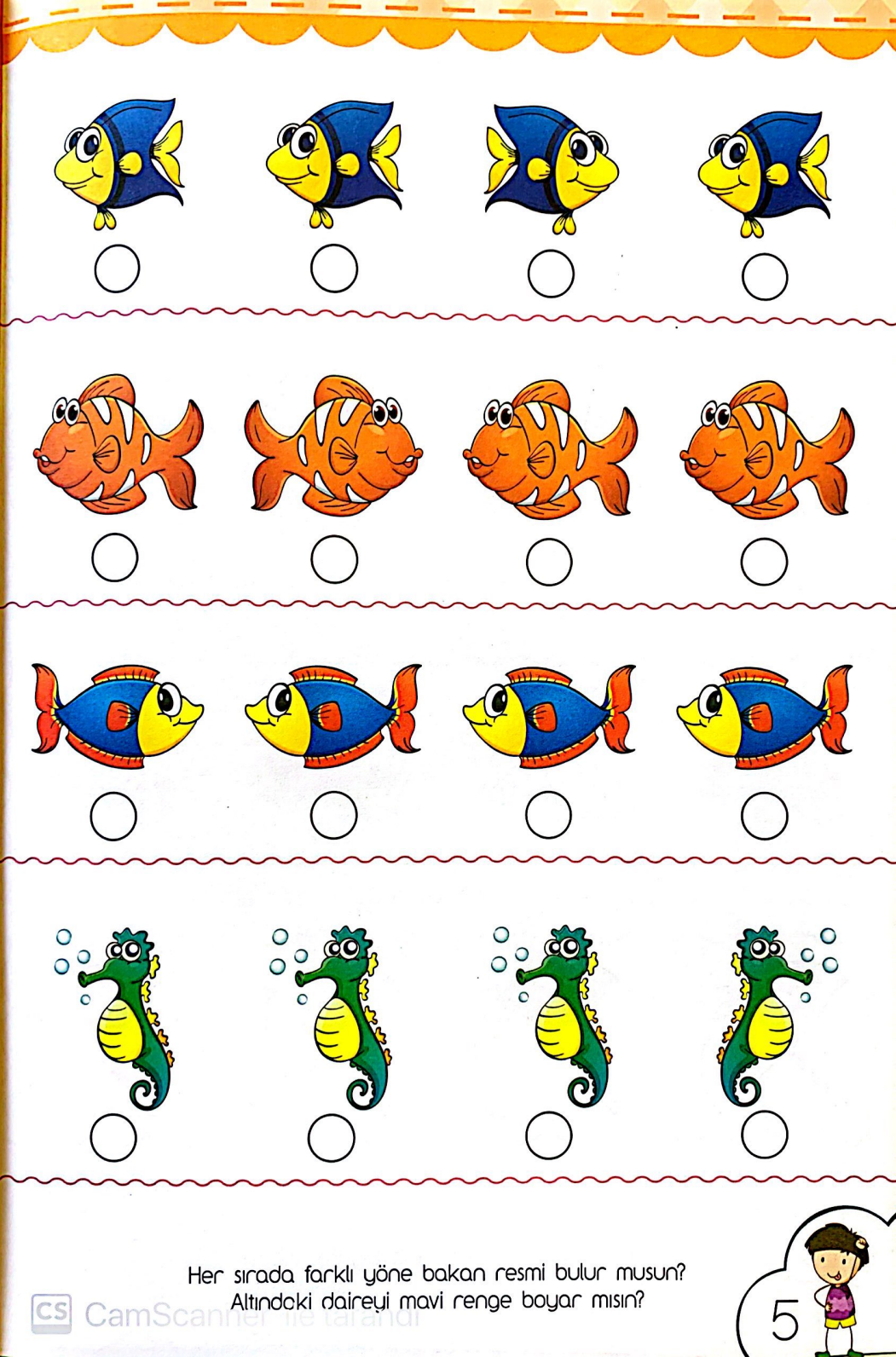

Her sırada farklı yöne bakan resmi bulur musun?
Altındaki daireyi mavi renge boyar mısın?

CamScanner ile tarandı

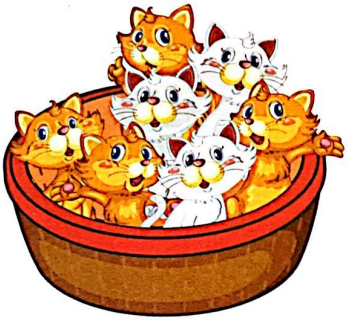

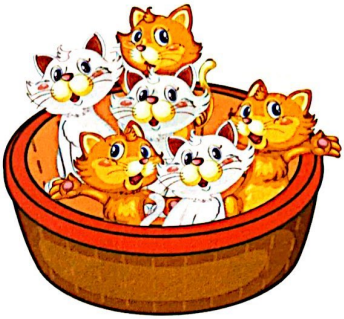

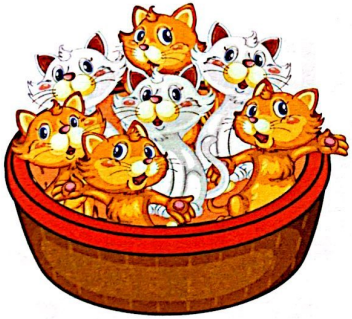

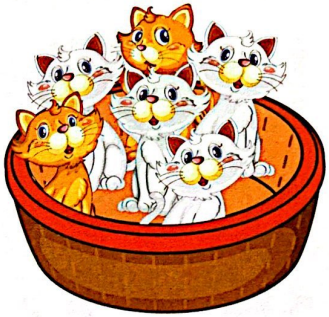

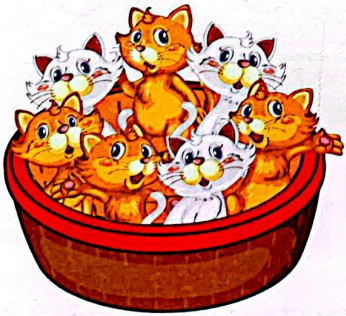

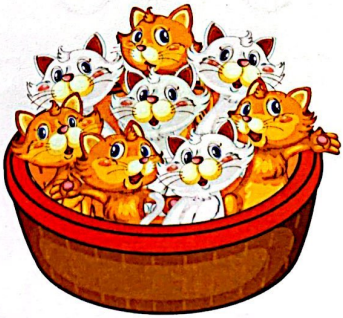

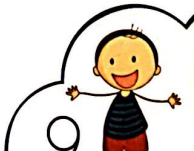

Hangi sepette kedi sayısı daha fazladır?
Fazla olanı yuvarlak içine alır mısın?

CamScanner

1

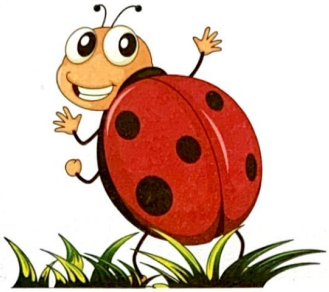

2

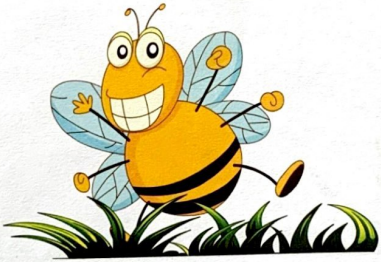

3

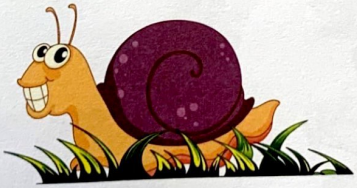

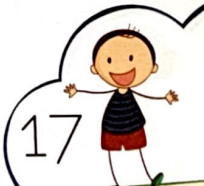

Çocuğunuzla birlikte bu sayfadaki resme

20 saniye bakıp, sayfayı çeviriniz.

CamScanner ile tarandı

1

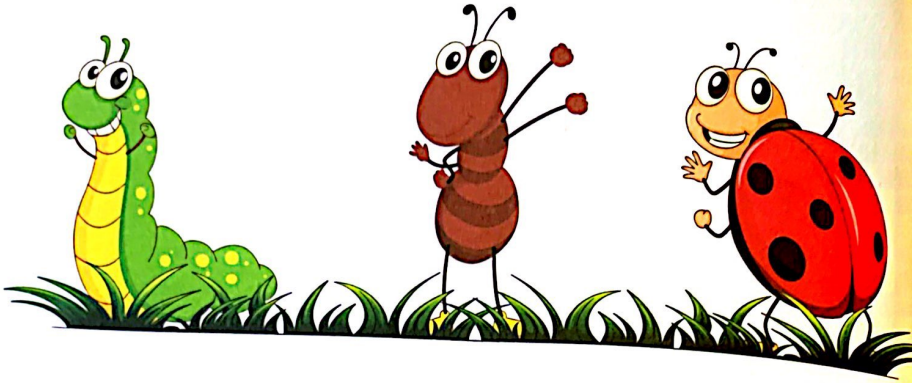

2

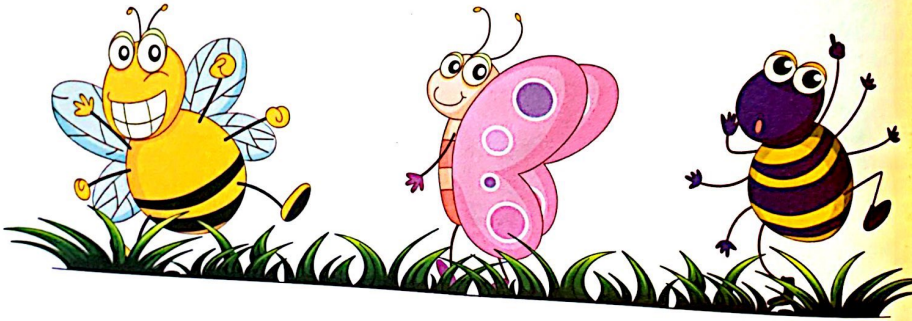

3

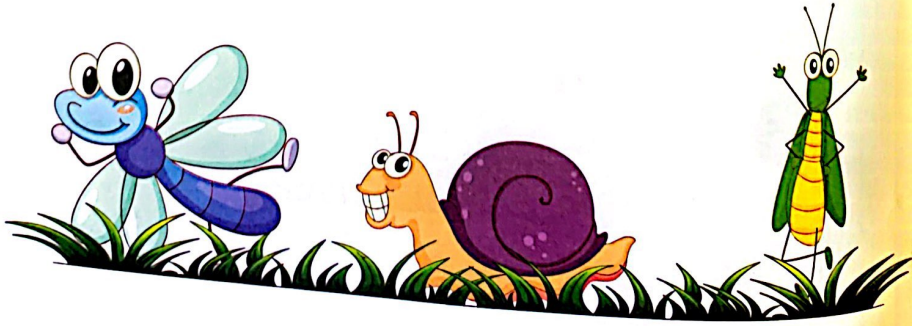

Her sırada bir önceki sayfada olan resmi bulur musun?

CamScanner ile tarandı

Yukarıdaki noktalar, küçükten büyüğe doğru çizgi ile birleştirildiğinde ortaya hangi şekil çıkar?
Ortaya çıkan şeklin altındaki daireyi yeşil renge boyar mısın?

CamScanner ile tarandı

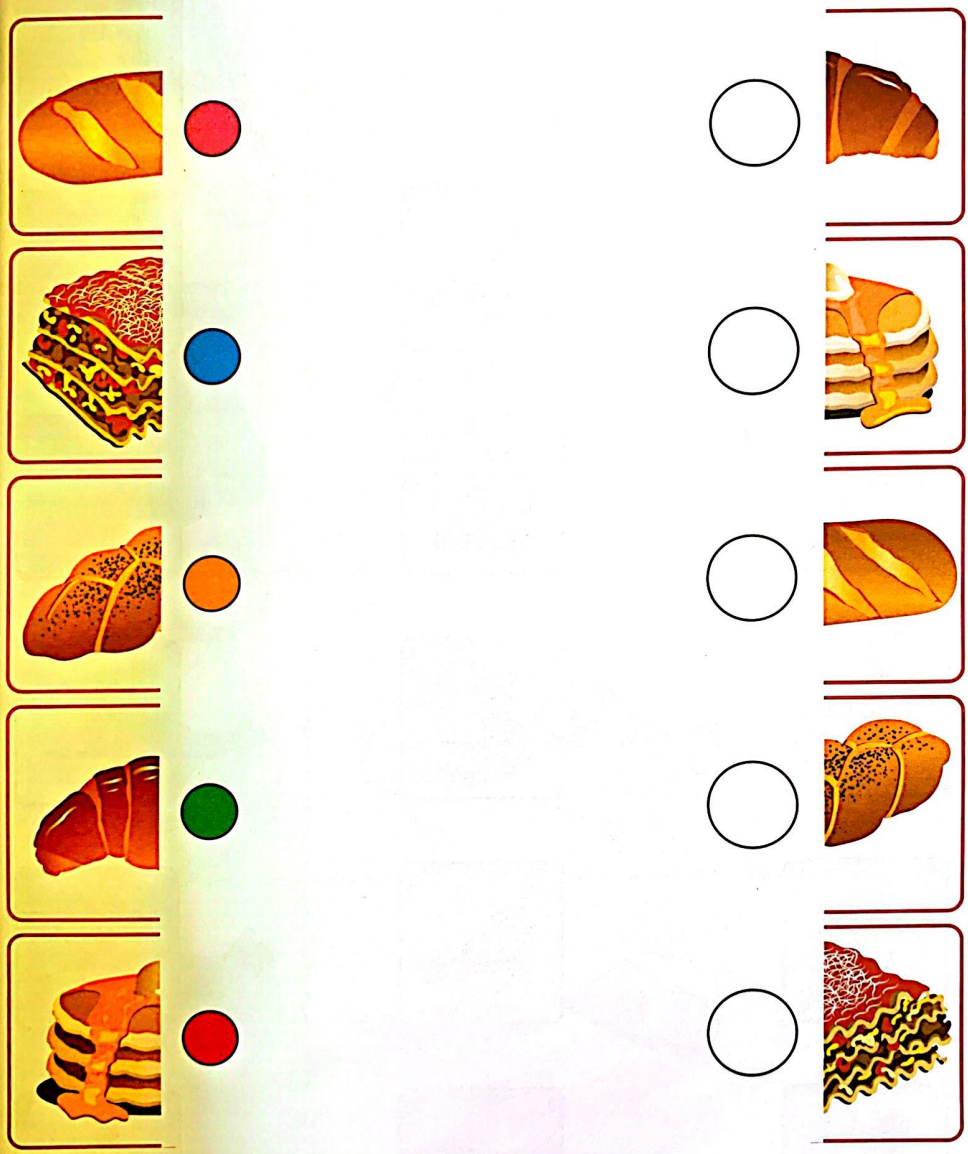

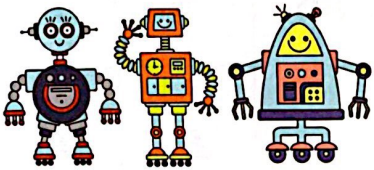

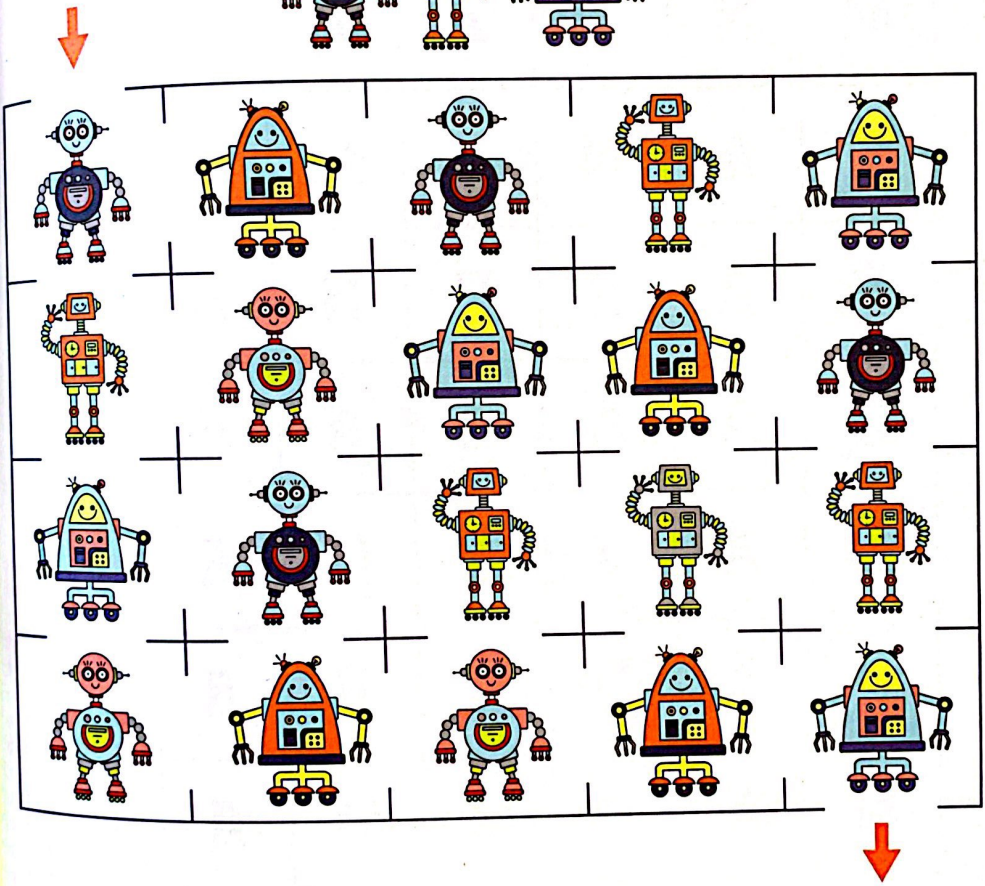

Soldaki yarım olan resimlerin diğer yarısını bulur musun?
Yanındaki daireyi, diğer yarısının daire rengine boyar mısın?

CamScanner ile tarandı

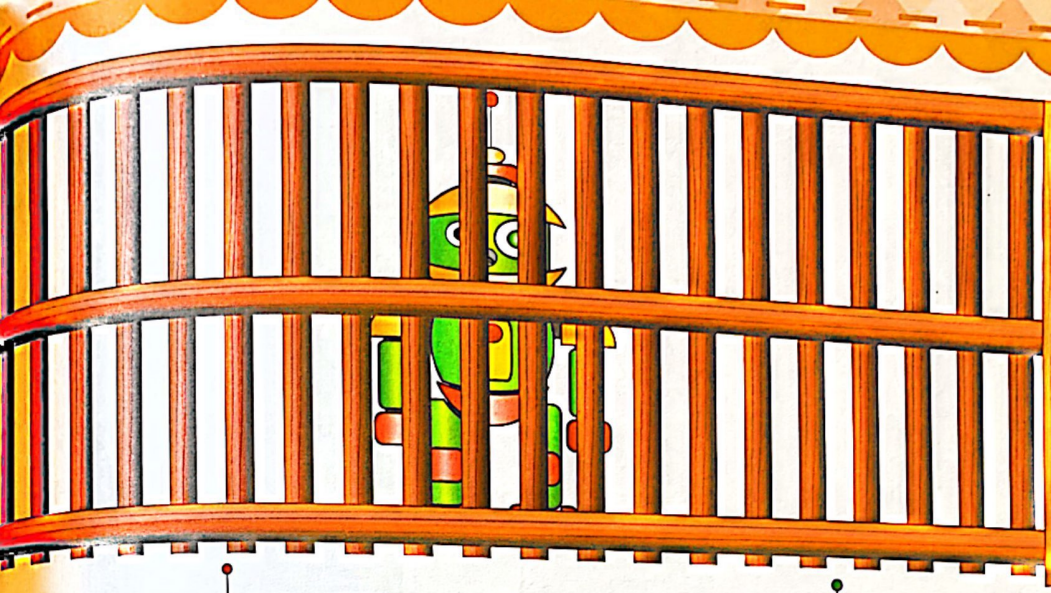

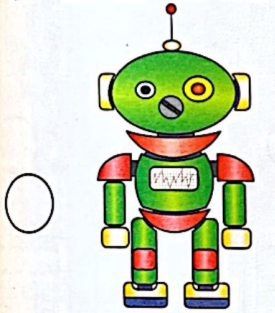

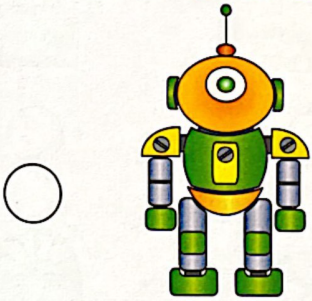

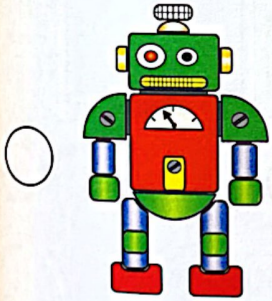

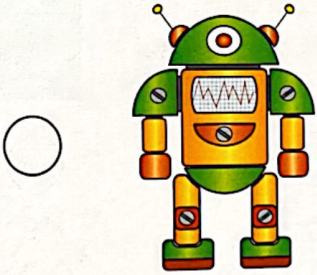

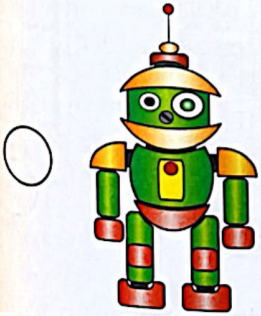

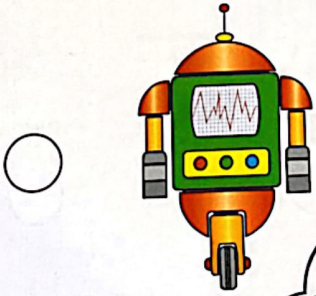

Yukarıdaki robotların sıralanışına göre
labirentin giriş kısmından başlayarak çıkışı bulunuz.

Çitlerin arkasındaki resmi bulup daireyi mavi renge boyayınız?

CamScanner

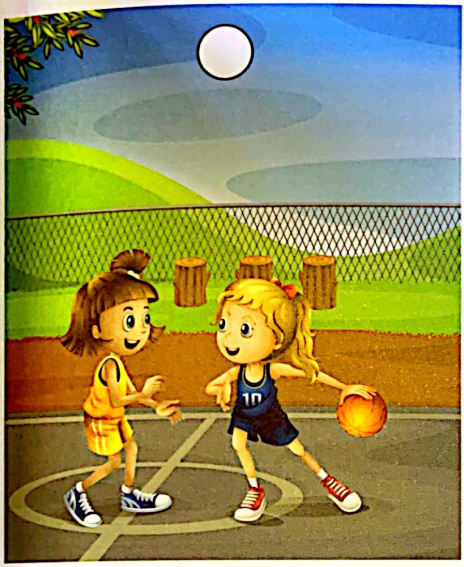

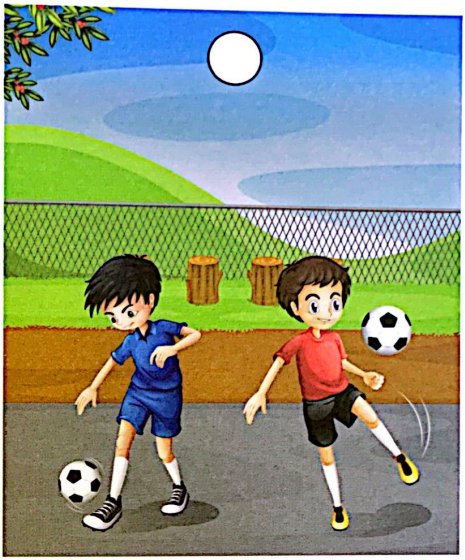

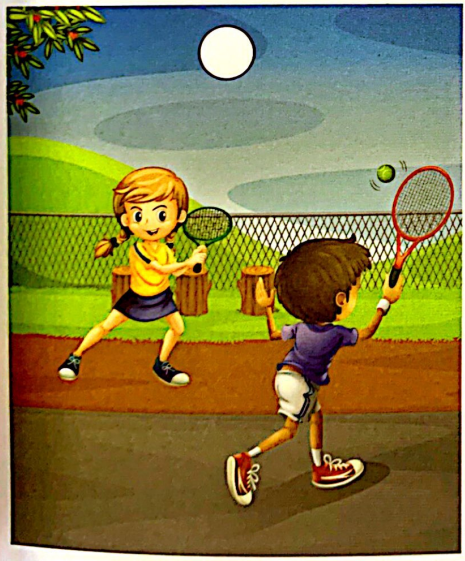

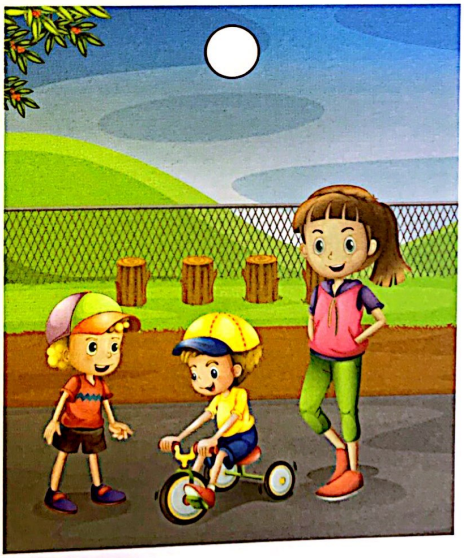

✓ Basketbol oynayan Yeliz ve Filiz'in dairesini kırmızıya,
✓ Tenis oynayan Çiğdem ve Erol'un dairesini maviye,
✓ Futbol oynayan Yalçın ve Koray'ın dairesini yeşile,
✓ Bisiklete binen Sametin dairesini pembeye boyayalım.

CamScanner ile tarandı

Yukarıdaki boyanmış kutulardaki modelin devamını boyayarak tamamlayınız.

CamScanner ile tarandı

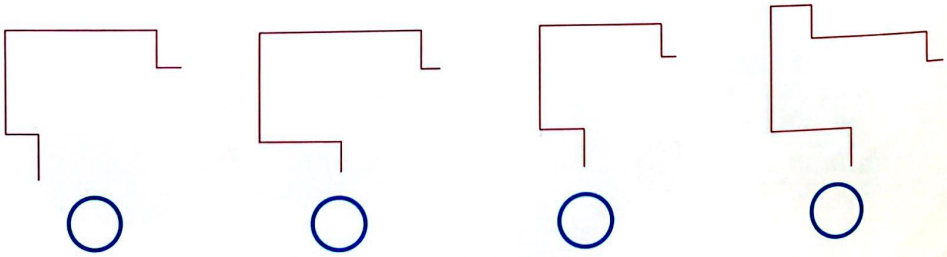

0 → 1 → 2 → 3 → 4 → 5 → 6 → 7 → 8 → 9

1	6	5	7	6	3
8	2	4	3	2	1
4	9	5	1	8	0
1	8	6	0	4	1
8	9	7	8	7	2
3	2	3	9	5	4

GİRİŞ

ÇIKIŞ

444 6 402 BAŞARAN YAYINLARI

(Bu sayfadaki resimleri çocuğun görmesini sağlayın ve sonrasında yönergeye göre anlatarak cevabını bulmasını isteyin.)
Rakam labirentinde sıfırdan başlayarak dokuza kadar olan rakamları

CamScanner

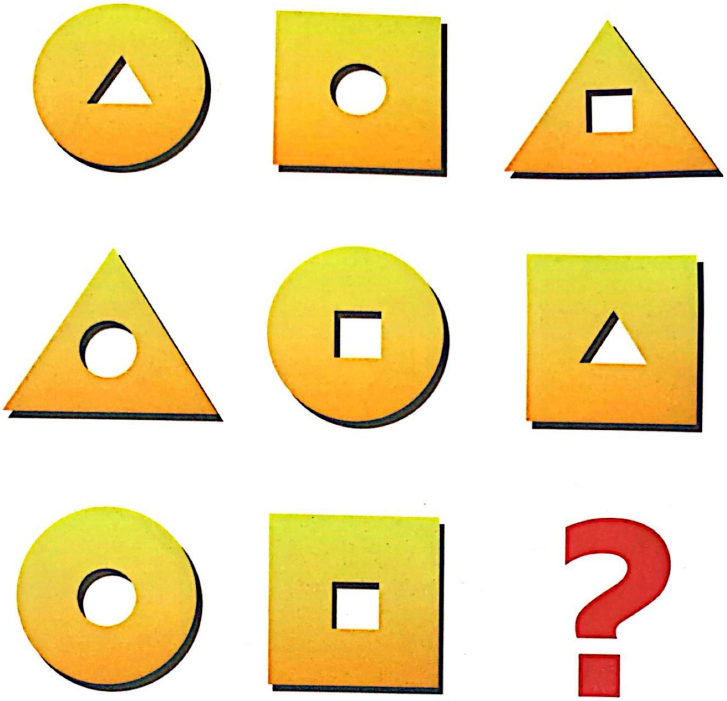

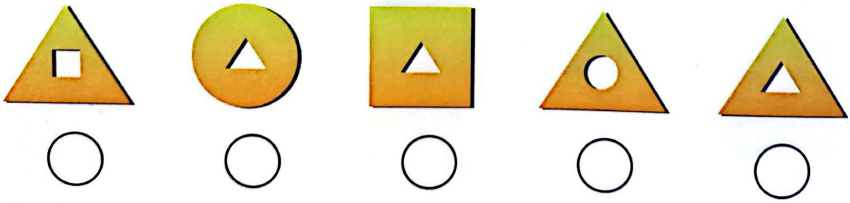

Yukarıdaki resme göre eksik olan şekli bulup, altındaki boş daireyi boyayalım.

CamScanner ile tarandı

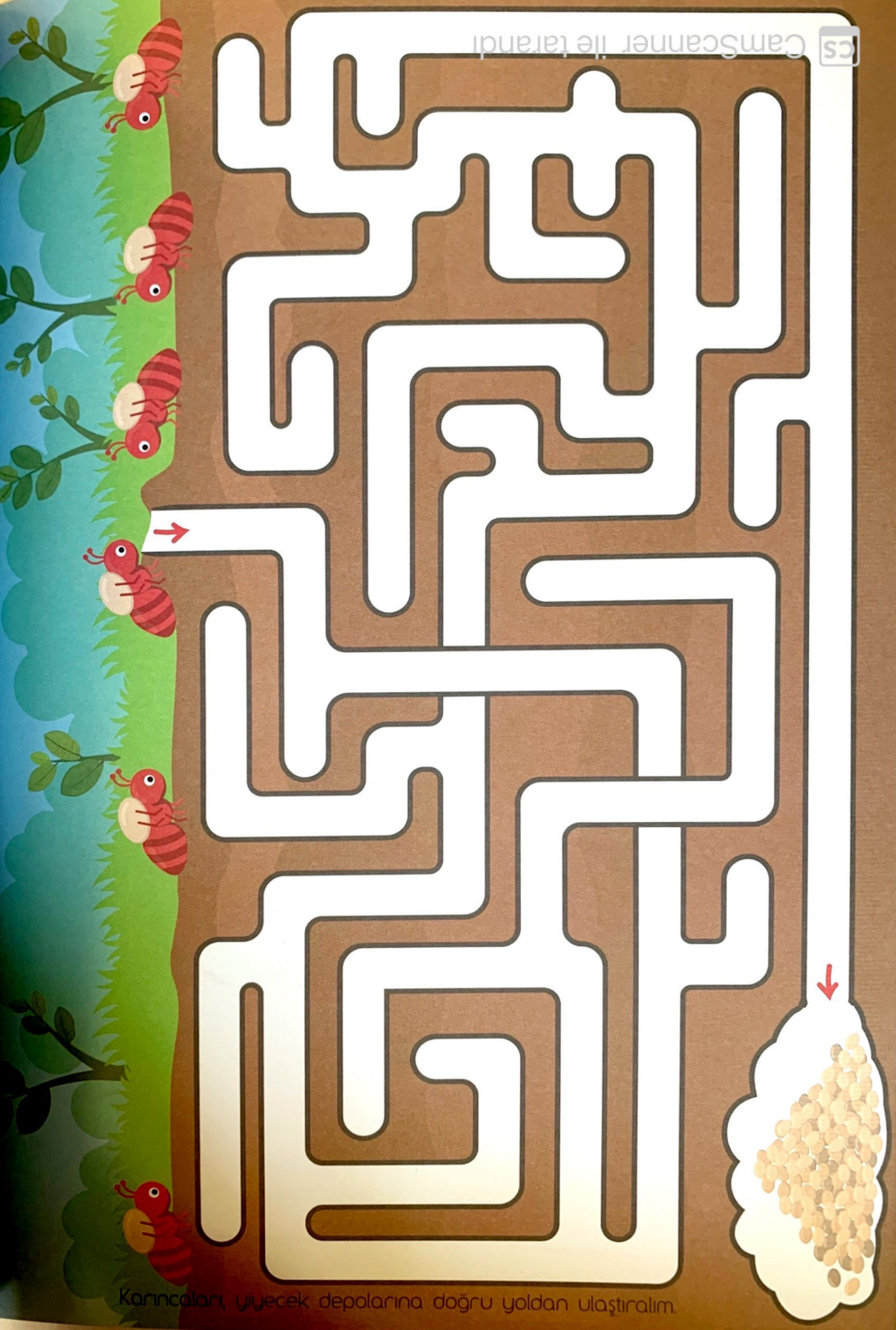

Karıncaları, yiyecek depolarına doğru yoldan ulaştıralım.

CamScanner ile tarandı